3. Shade the fraction shown of each shape.

a $\frac{1}{3}$

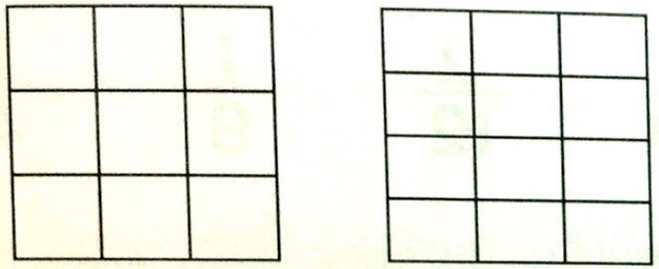

b $\frac{1}{5}$

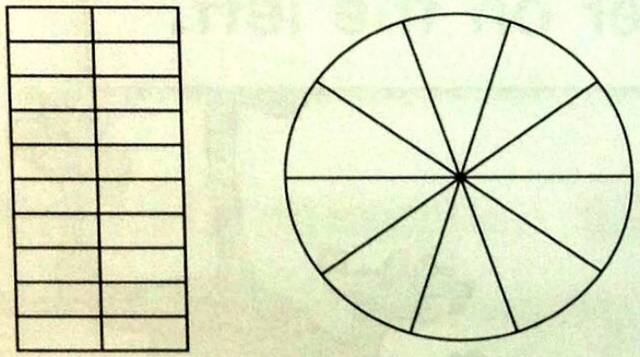

c $\frac{1}{2}$

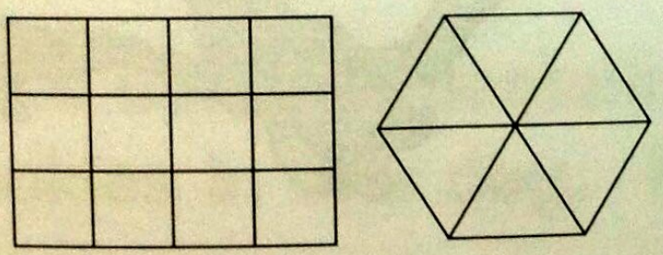

d $\frac{3}{4}$

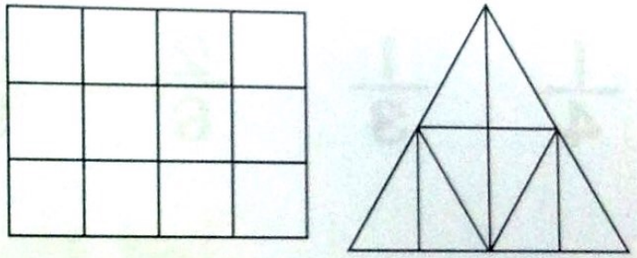

e $\frac{4}{10}$

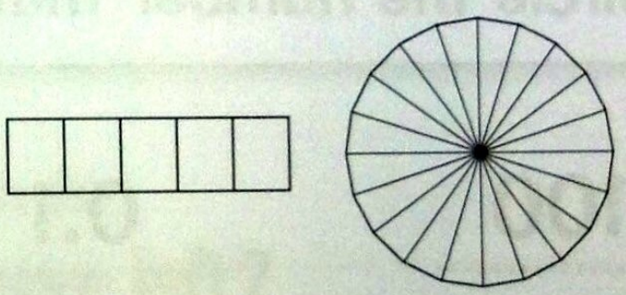

f $\frac{6}{9}$

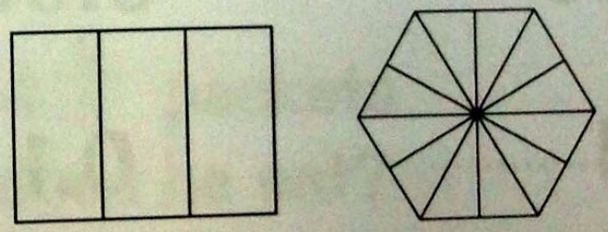