Pirate Map Coordinates

I can read, write and plot coordinates in the first quadrant.

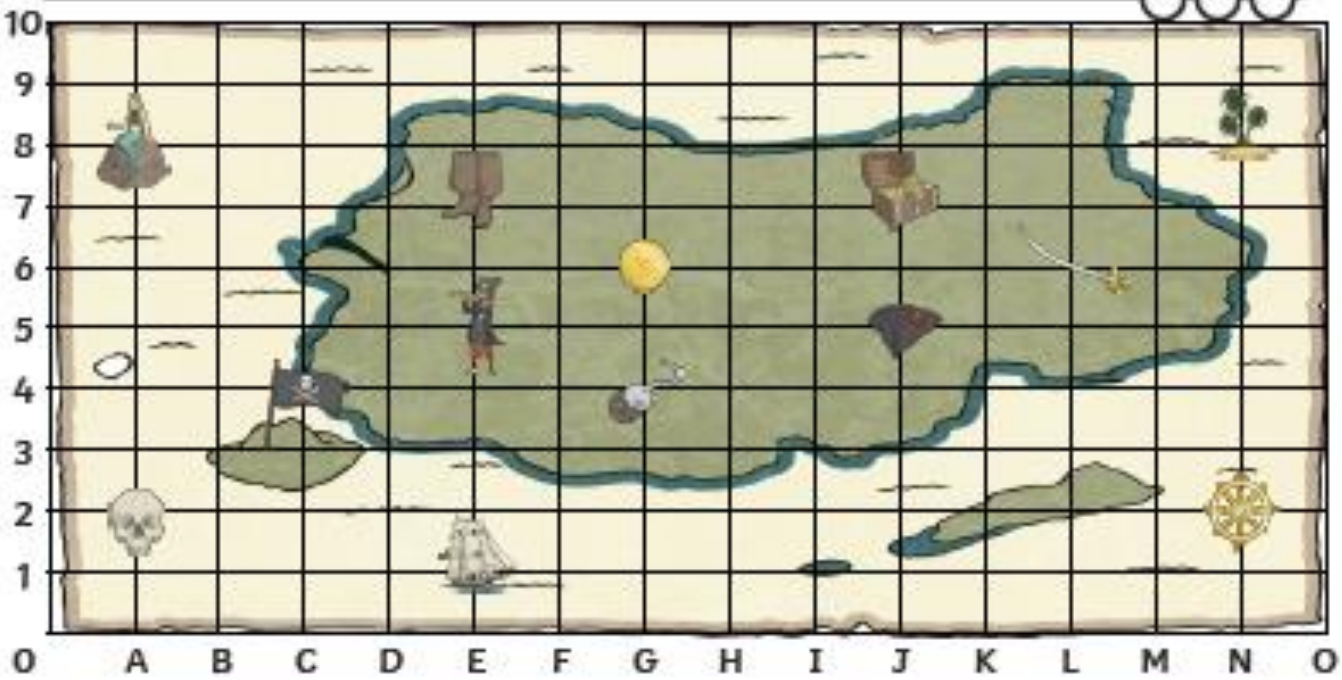

What is at these coordinates on the pirate map?	Write the coordinate of these places on the pirate map:	Plot these coordinates on the grid using a cross.
(E,5) - _____	- (,)	(B,1)
(G,6) - _____	- (,)	(N,5)
(L,6) - _____	- (,)	(I,5)
(J,7) - _____	- (,)	(D,9)
(A,8) - _____	- (,)	(H,10)